Valentine's Day Ten Frame Addition

Complete the number sentence to make 10.

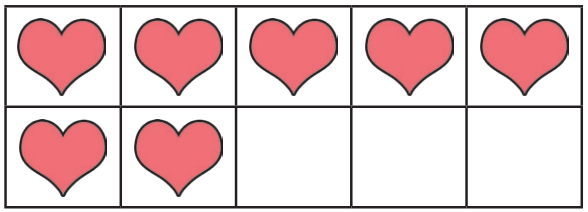

7 + ☐ = 10

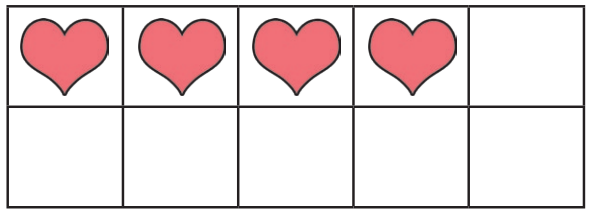

4 + ☐ = 10

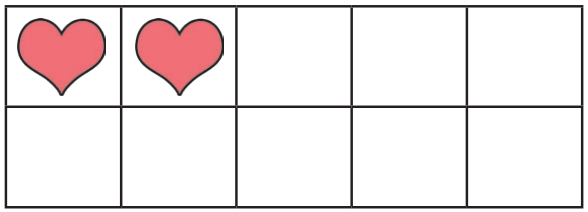

2 + ☐ = 10

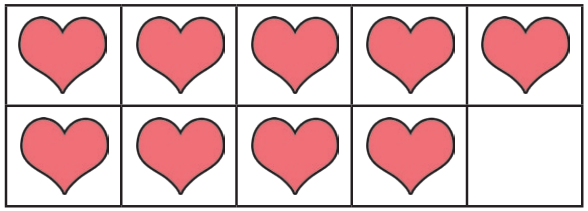

9 + ☐ = 10

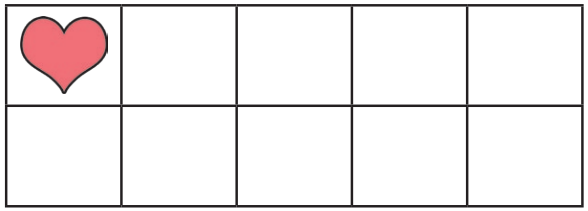

1 + ☐ = 10

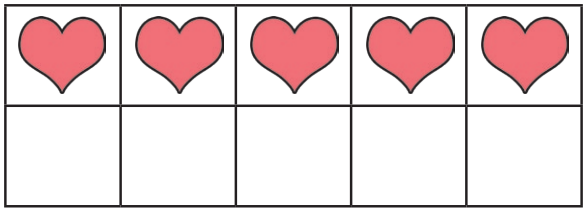

5 + ☐ = 10

Valentine's Day Ten Frame Addition

Complete the number sentence to make 10.

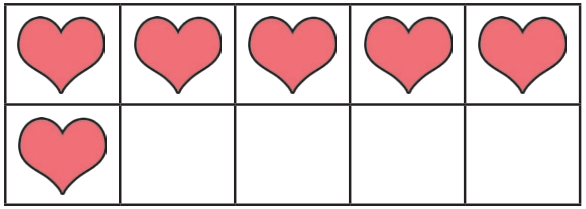

6 + ☐ = 10

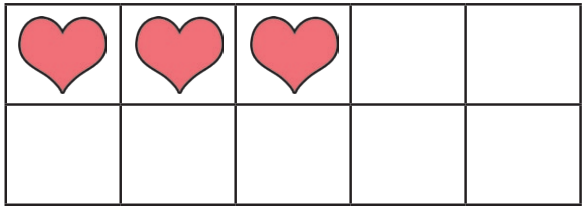

3 + ☐ = 10

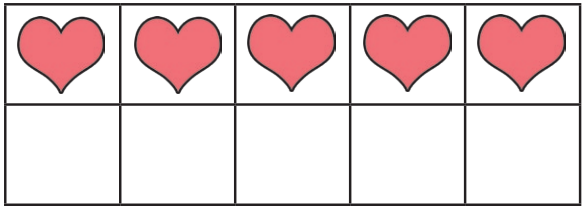

5 + ☐ = ☐

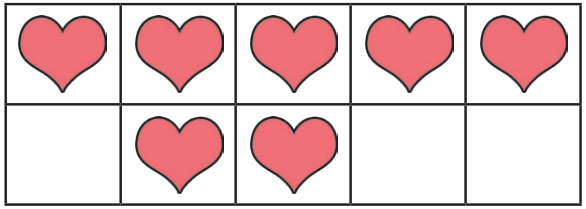

☐ + ☐ = ☐

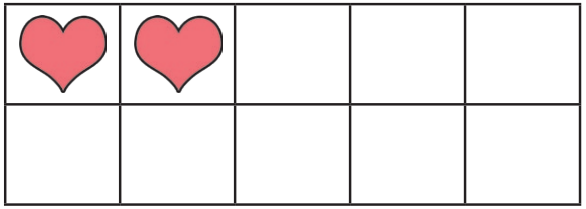

☐ + ☐ = ☐

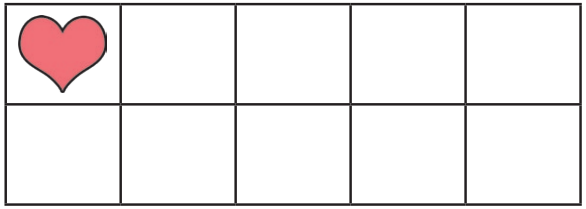

☐ + ☐ = ☐

Write your own number sentence: ☐ + ☐ =